Count money – notes and coins

1 Complete the part-whole models.

a)

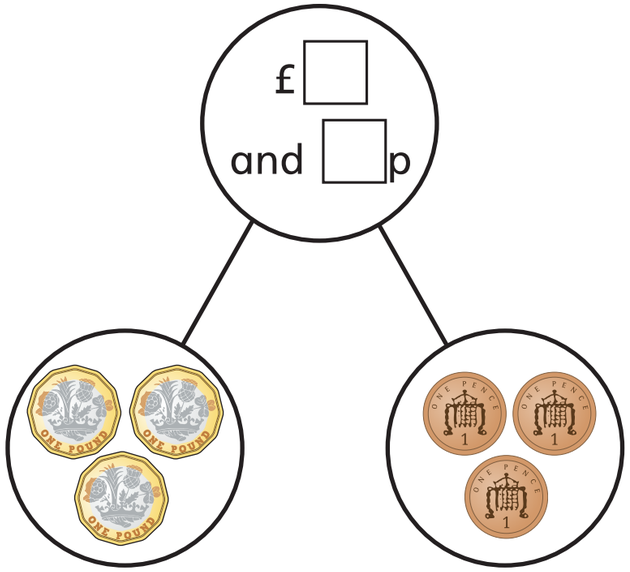

b)

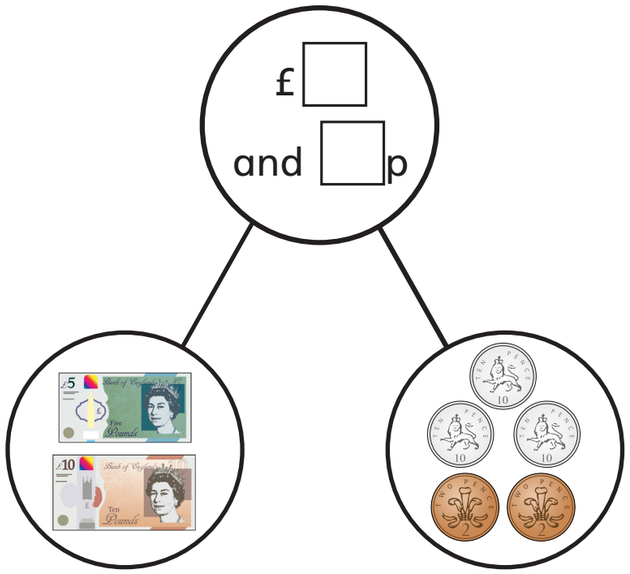

2 How much money is there altogether?

a)

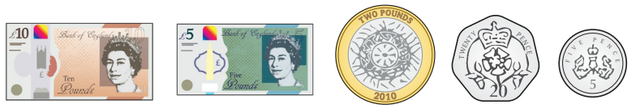

There is £ ☐ and ☐ p.

b)

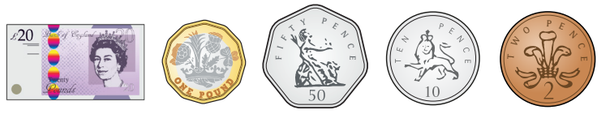

There is £ ☐ and ☐ p.

c)

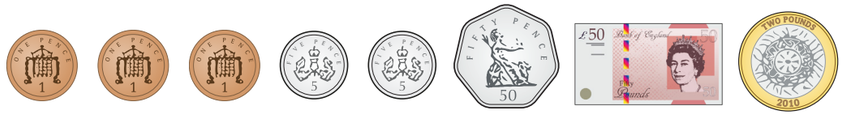

There is £ ☐ and ☐ p.

d)

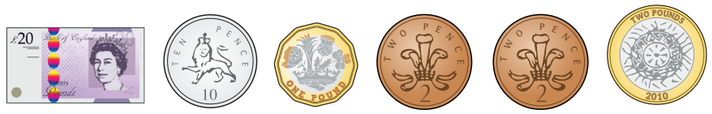

There is £ ☐ and ☐ p.

© White Rose Maths 2019

3 Complete the additions.

a) £5 + £1 + 50p + 5p = £ ☐ and ☐ p

b) £10 + £1 + 2p + 1p = £ ☐ and ☐ p

c) £ ☐ and ☐ p = £50 + £20 + 50p + 2p

d) £5 + 20p + 2p + £1 = £ ☐ and ☐ p

4 Fill in the gaps to make the statements correct.

a) £ ☐ + £1 + 50p + 10p = £21 and ☐ p

b) £10 + £2 + 20p + ☐ p + 2p = £12 and 72p

c) £5 + ☐ p = £5 + 5p + 20p + 50p + 2p

5

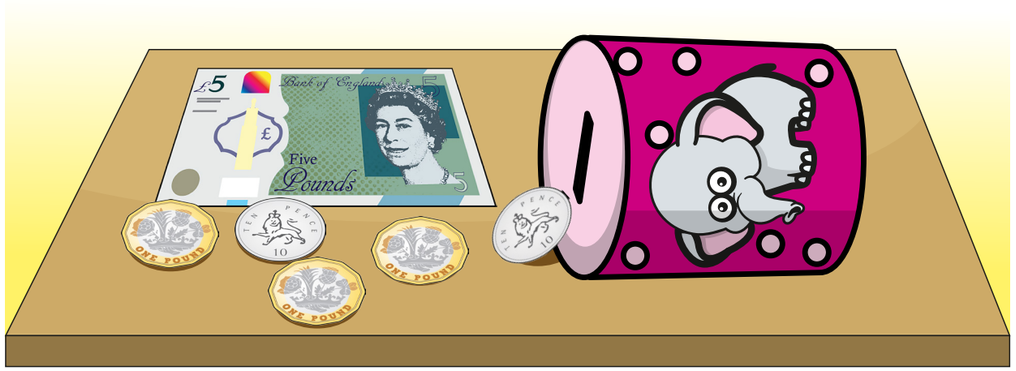

Ron has £18 and 63p in his money box.

He empties the money onto the table, but some falls on the floor.

How much money falls on the floor?

£ ☐ and ☐ p

What coins or notes could they be?

6 Annie has some coins in her hand.

Amir has some notes in his hand.

Who has more money? Circle your answer.

Annie **Amir** **can't tell**

How do you know?

© White Rose Maths 2019